2 Times Table Maths Mastery Mat

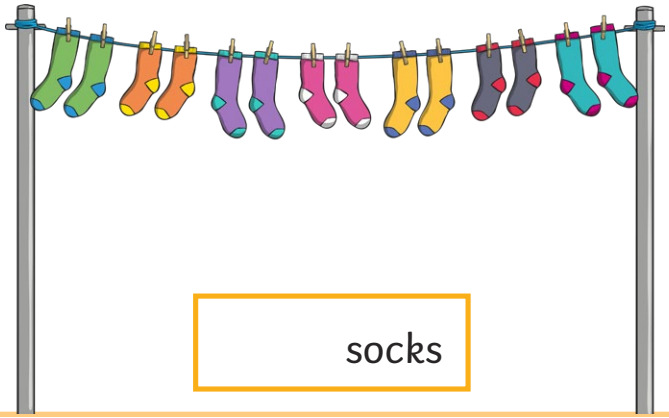

Count the pairs of socks in twos. How many are there altogether?

socks

A tomato plant grows 2cm a week. How many weeks does it take the plant to grow 24cm?

weeks

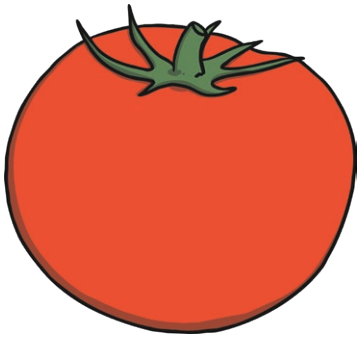

Complete the fact family.

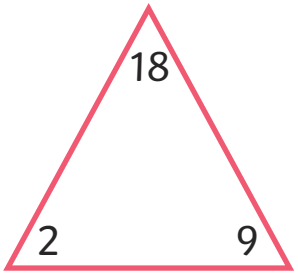

☐ × ☐ = ☐ ☐ ÷ ☐ = ☐

☐ × ☐ = ☐ ☐ ÷ ☐ = ☐

Circle the calculations that are correct.

3 × 2 = 6 12 ÷ 2 = 7

2 × 11 = 24 10 ÷ 5 = 2

2 × 4 = 8 20 ÷ 2 = 10

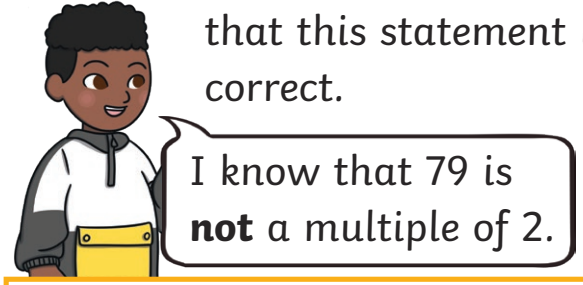

Explain how you know that this statement is correct.

Draw an array to match this calculation.

8 × 2 = ☐

2 Times Table Maths Mastery Mat

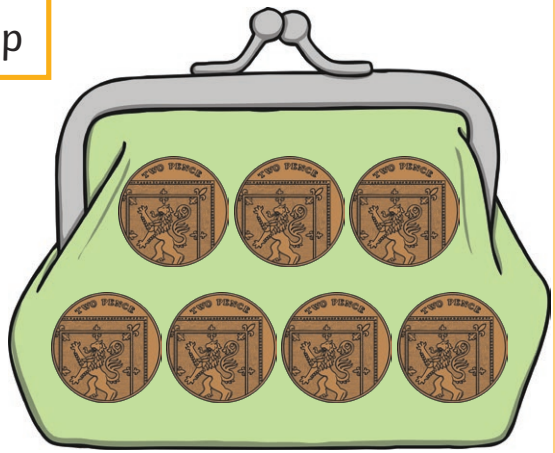

How much money is in the purse?

p

Complete the number statements by using a < , > or = symbol.

4 × 2 ☐ 2 + 2 + 2 + 2

6 × 2 ☐ 2 + 2 + 2 + 2

Draw a model to match the sentence.

There are 3 equal groups of 2.

Fill in the missing boxes.

18 ÷ ☐ = 9

☐ × 2 = 22

☐ = 8 × 2

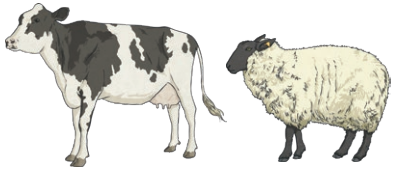

Solve this problem.

The farmer owns double the number of sheep compared to cows.

If the farmer has 24 sheep, how many cows does he own?

cows

Complete the number sequences.

46		50	52		

	10	8			

2 Times Table Maths Mastery Mat **Answers**

Count the pairs of socks in twos. How many are there altogether?

14 socks

A tomato plant grows 2cm a week. How many weeks does it take the plant to grow 24cm?

12 weeks

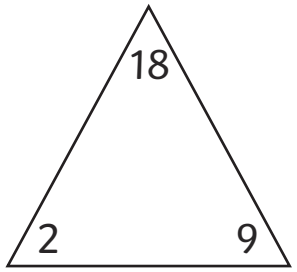

Complete the fact family.

2 × **9** = **18** **18** ÷ **2** = **9**

9 × **2** = **18** **18** ÷ **9** = **2**

Circle the calculations that are correct.

3 × 2 = 6 12 ÷ 2 = 7

2 × 11 = 24 10 ÷ 5 = 2

2 × 4 = 8 20 ÷ 2 = 10

Explain how you know that this statement is correct.

79 is an odd number and all multiples of 2 are even numbers. They have a 0, 2, 4, 6 or 8 digit in the ones place of the number.

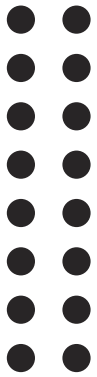

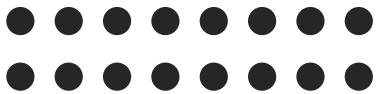

Draw an array to match this calculation.

8 × 2 = **16**

2 Times Table Maths Mastery Mat **Answers**

How much money is in the purse?

14p

Complete the number statements by using a < , > or = symbol.

4 × 2 **=** 2 + 2 + 2 + 2

6 × 2 **>** 2 + 2 + 2 + 2

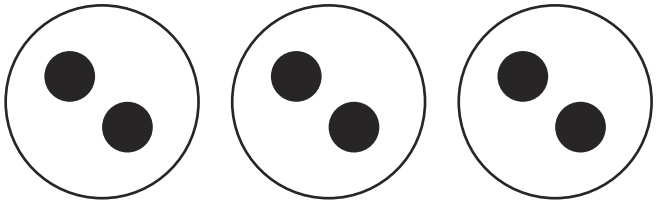

Draw a model to match the sentence.

There are 3 equal groups of 2.

Fill in the missing boxes.

18 ÷ **2** = 9

11 × 2 = 22

16 = 8 × 2

Solve this problem.

The farmer owns double the number of sheep compared to cows.

If the farmer has 24 sheep, how many cows does he own?

12 cows

Complete the number sequences.

46	**48**	50	52	**54**	**56**

12	10	8	**6**	**4**	**2**